Name: .....

Instructions: Count the objects in each box then match them to the correct numeral.

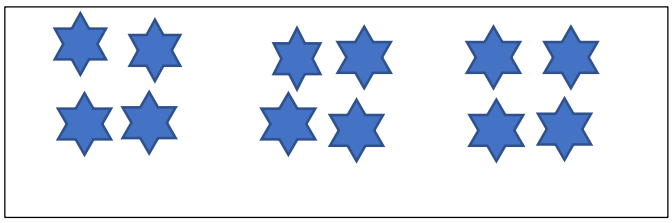

13

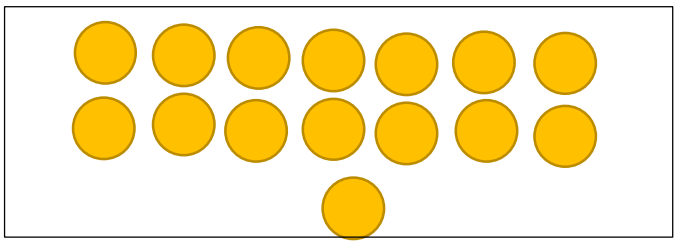

11

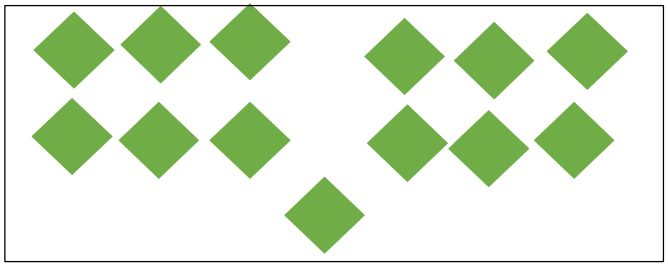

12

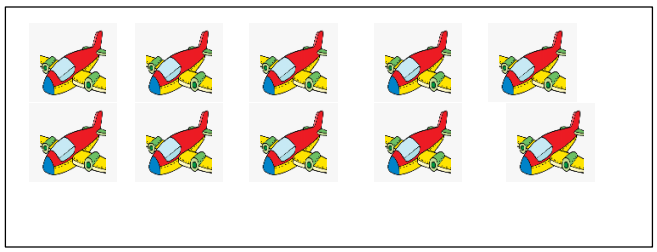

15

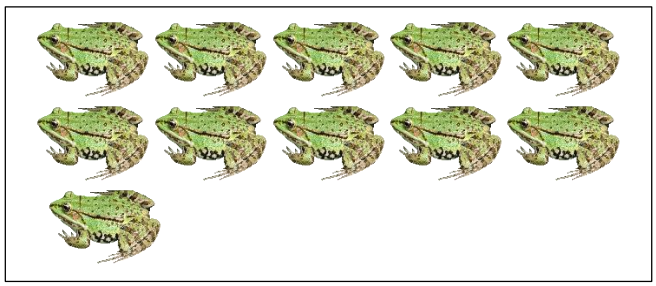

10

MINISTRY OF EDUCATION

Name: .....

Circle the biggest fish. 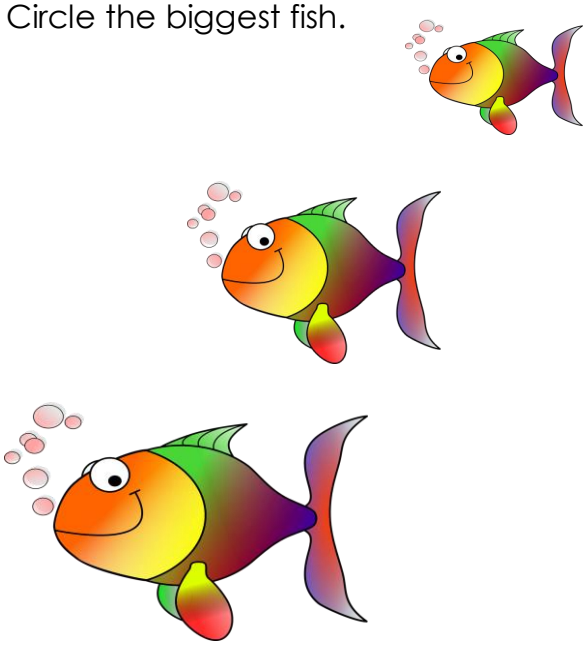	Circle the tallest girl. 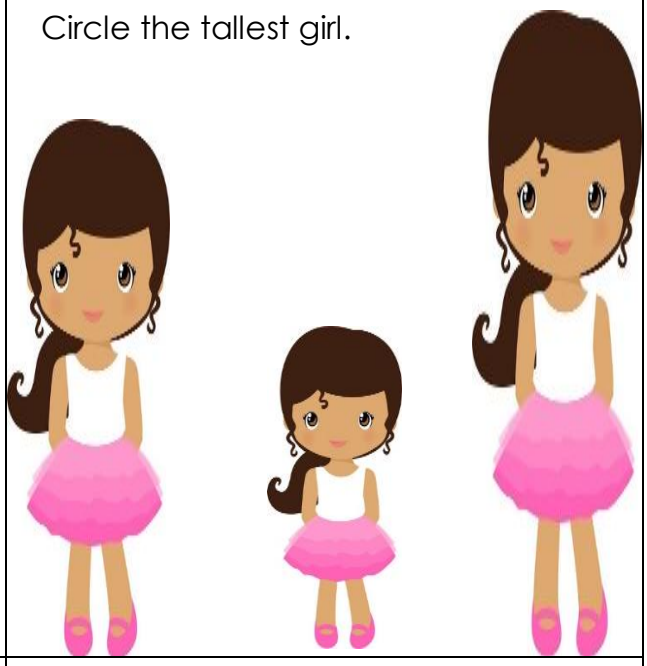
Put an X on the tall giraffe. 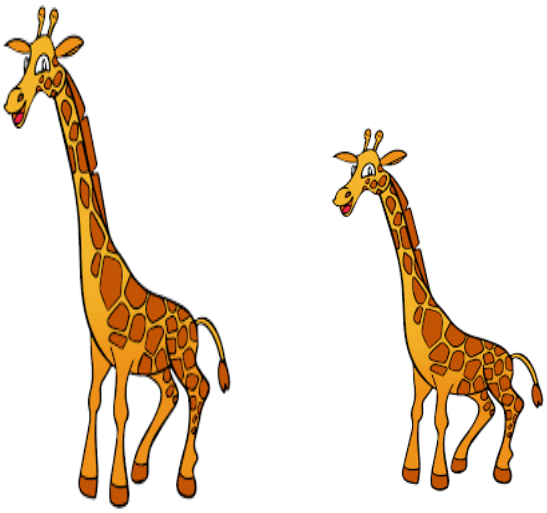	Draw and colour three balls of different sizes. Circle the bigger one.

MINISTRY OF EDUCATION

Name: .....

Instructions: Draw a line from the ● next to the numeral to the ● next to its number name.

15 ●	● **ten**
14 ●	● **eleven**
13 ●	● **twelve**
12 ●	● **thirteen**
11 ●	● **fourteen**
10 ●	● **fifteen**

Year 2 Week 12 Day 3

Name: .....

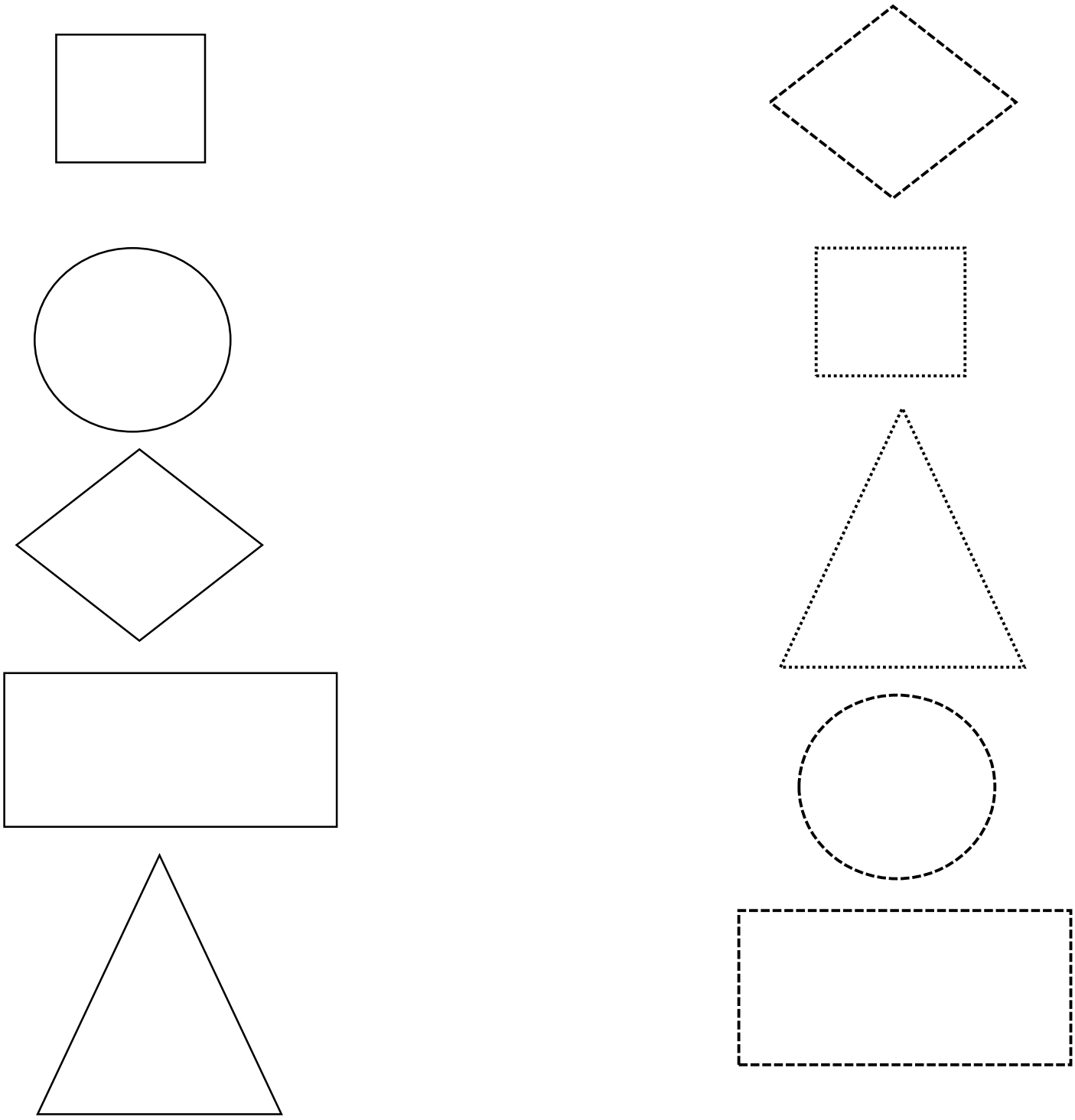

Instruction: Match the shapes that are the same.

MINISTRY OF EDUCATION

Name: .....

Instructions: Draw to show the various quantities.

8

14

7

9

MINISTRY OF EDUCATION